ATIVIDADE DE MATEMÁTICA

1º ANO

Bem vindos ao Blog Estrelinha Pedagógica.

Leia abaixo o que pode e o que não pode.

Ficarei feliz se esta atividade fizer parte do seu planejamento;

Bom trabalho!

<u>Este material foi elaborado pelo o blog estrelinhapedagogica.com.br</u>

As atividades deste blog são protegidas pela lei 9.610/98, dos direitos autorais. Esse conteúdo é exclusivo para os professores apoio pedagógico em sala, reforço escolar e para os pais que auxiliem na aprendizagem dos seus filhos. Proibido a circulação em Whats App, Instagram, Drive ou qualquer rede social. PROIBIDO COLOCAR NO EM PDF NO WHAT App Sem Link. Marque o blog pois ficarei feliz.

Não autorizo venda desse conteúdo.

Threads: Valéria Dias Atividades Pedagógicas

Instagram: @professoravaleriadias

1) COMPLETE O QUADRO:

DESENHO	ESCRITA DO NÚMERO POR EXTENSO	NÚMERO
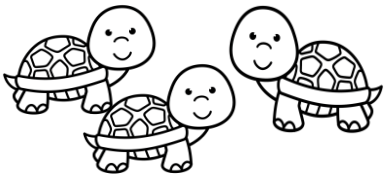	TRÊS	
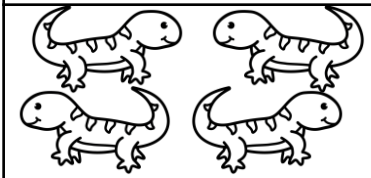		4
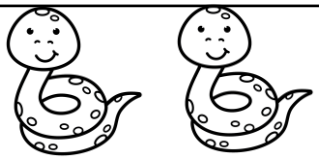	DOIS	
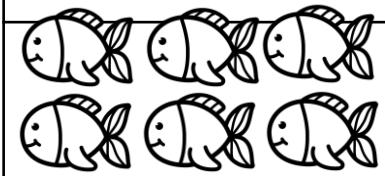	SEIS	
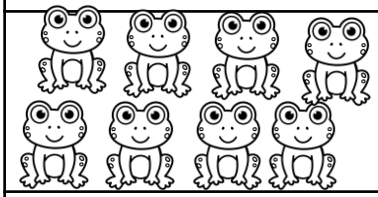		8
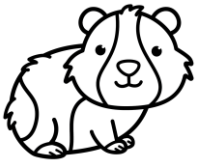		1
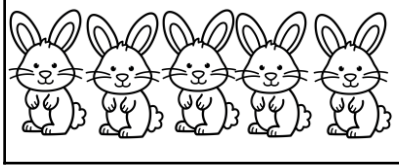	CINCO	

2)VAMOS CALCULAR AS ADIÇÕES?

Estrelinha Pedagógica

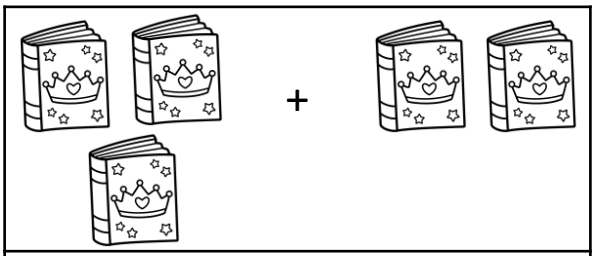

3 + 2 = _____

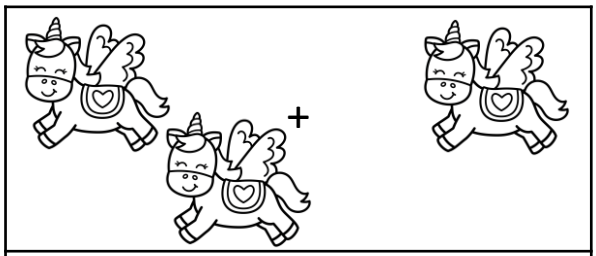

2 + 1 = _____

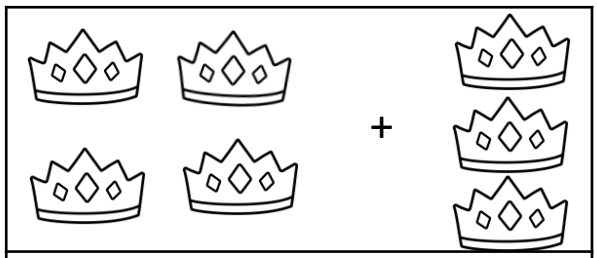

4 + 3 = _____

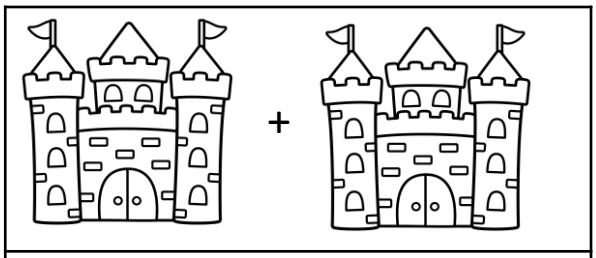

1 + 1 = _____

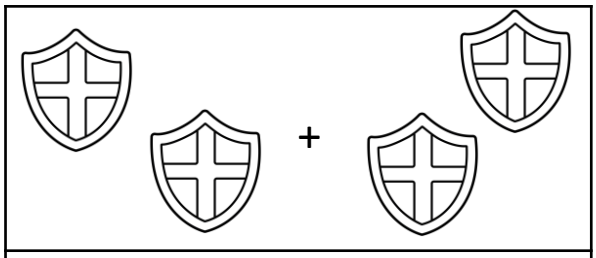

2 + 2 = _____

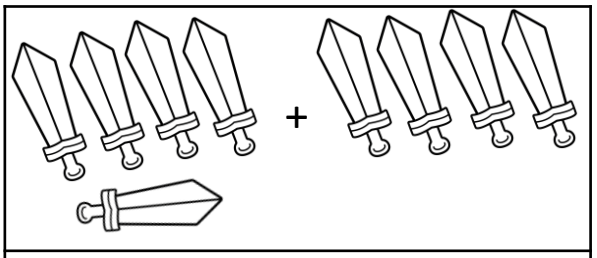

5 + 4 = _____

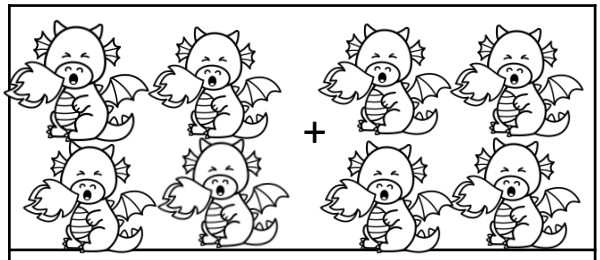

4 + 4 = _____

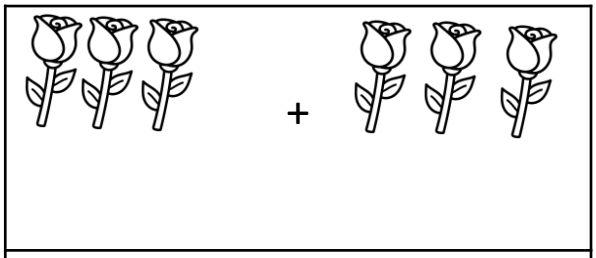

3 + 3 = _____

VAMOS CALCULAR AS SUBTRAÇÕES?

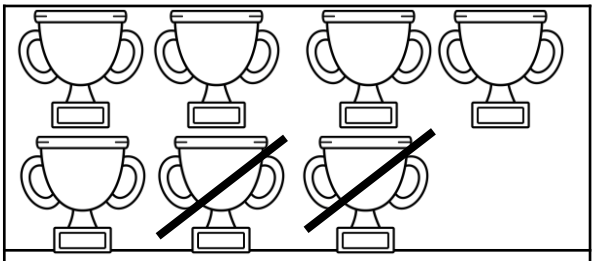

7 - 2 = _____

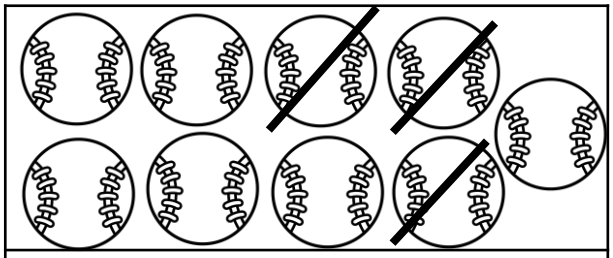

9 - 3 = _____

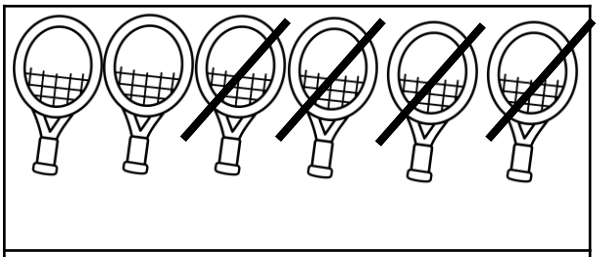

6 - 4 = _____

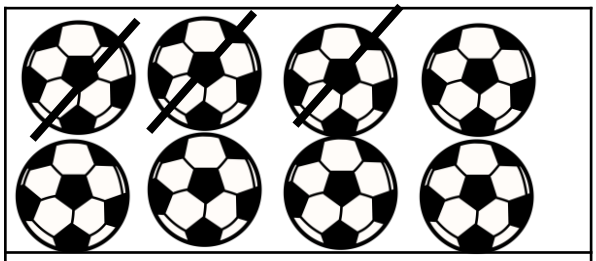

8 - 3 = _____

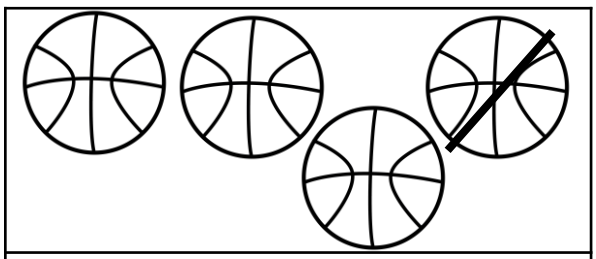

4 - 1 = _____

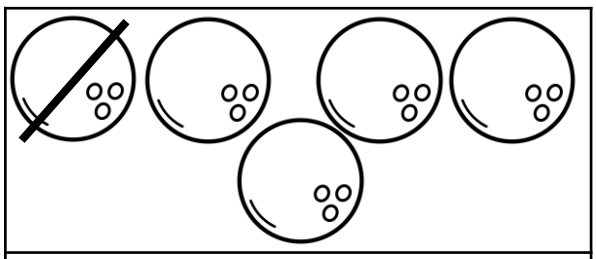

5 - 1 = _____

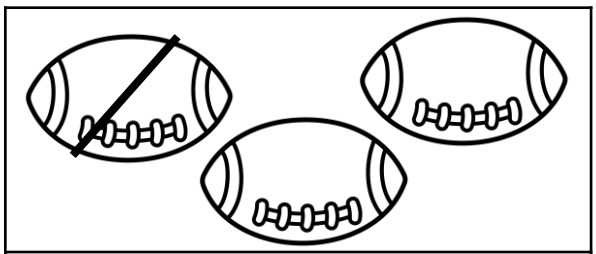

3 - 1 = _____

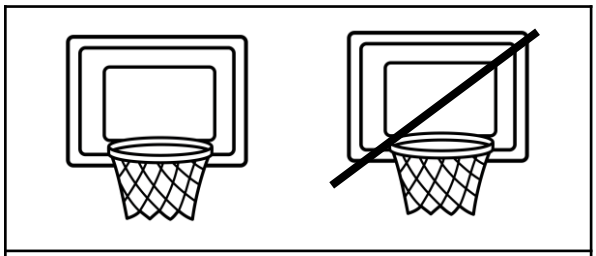

2 - 1 = _____

1)

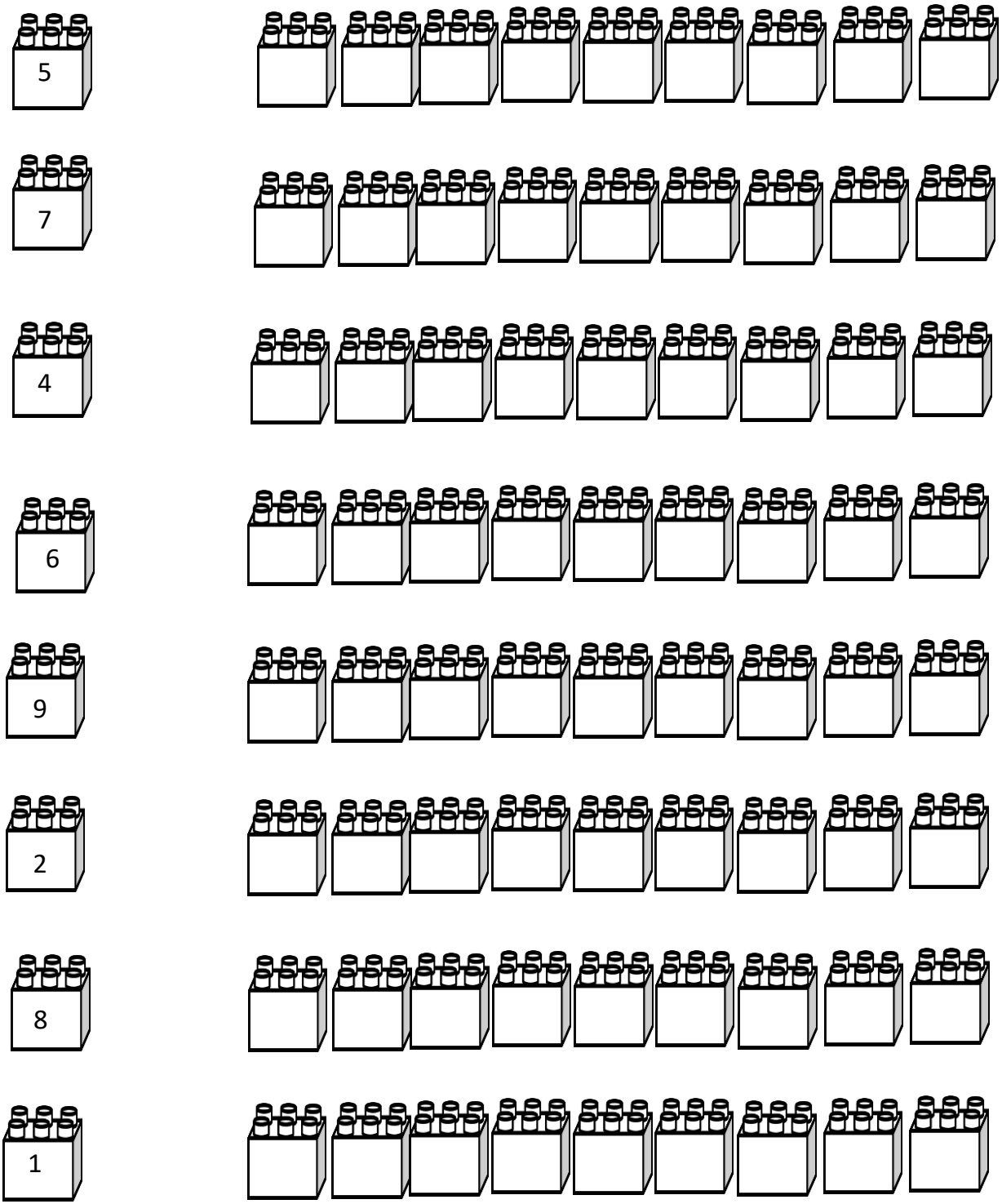

PINTE OS QUADRINHOS DE CADA LINHA PARA QUE ELES TOTALIZEM A QUANTIDADE INDICADA:

2)

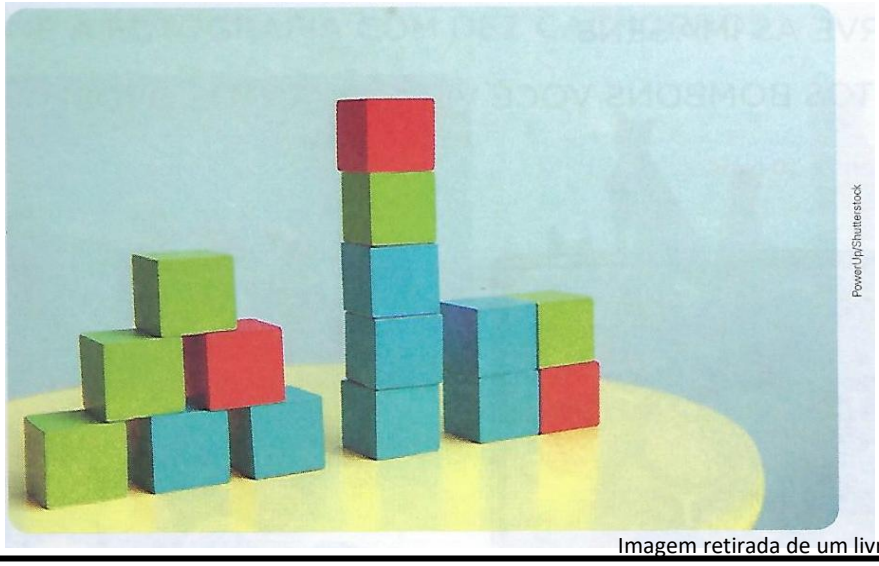

CONTE OS BLOCOS DE MONTAR CONSIDERANDO AS SUAS CORES.

Imagem retirada de um livro

A) QUANTOS BLOCOS SÃO AZUIS? _____

B) QUANTOS BLOCOS SÃO VERDES? _____

c) QUANTOS BLOCOS SÃO VERMELHOS? _____

D) HÁ QUANTOS BLOCOS VERDES E VERMEELHOS JUNTOS? _____

RESOLVA COM ATENÇÃO:

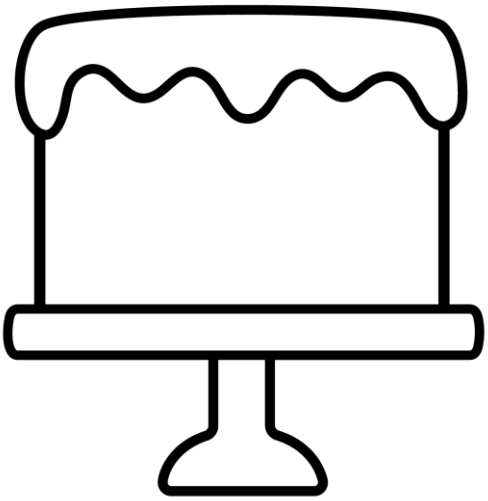

A) PEDRO ESTÁ FAZENDO ANIVERSÁRIO. ELE TEMA MAIS DE CINCO ANOS E MENOS DE SETE ANOS. QUANTOS ANOS PEDRO ESTÁ FAZENDO? DESENHE A VELA COM A IDADE CORRETA NO BOLO DELE.

RESPOSTA: PEDRO ESTÁ FAZENDO _____ANOS.

3)

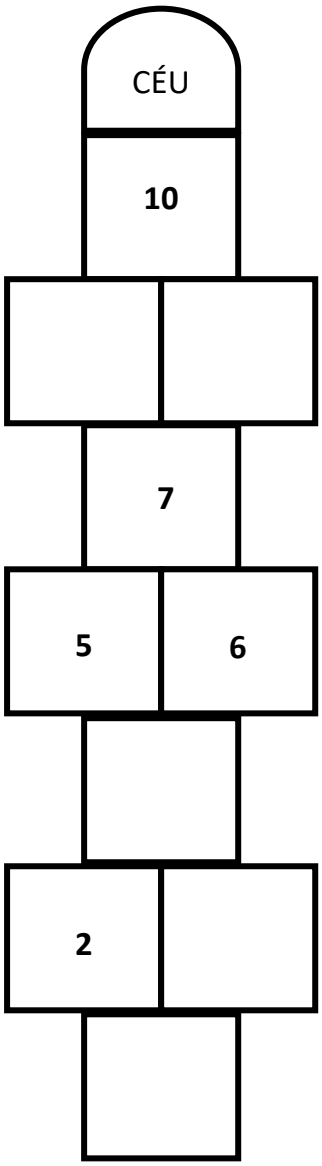

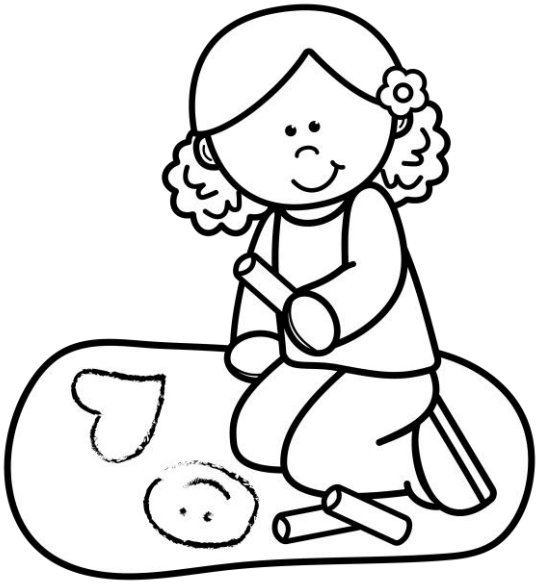

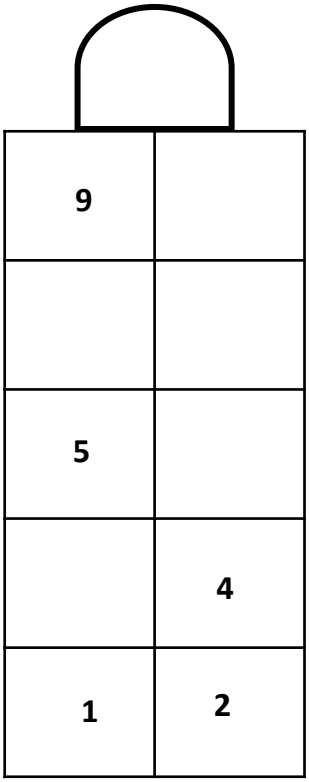

ESCREVA OS NÚMEROS QUE FALTAM NAS AMARELINHAS.

---

4)ESCREVA OS NÚMEROS ABAIXO COM ATENÇÃO:

1 - 1 - 1 - 1 - .....

2 - 2 - 2 - 2 - .....

3 - 3 - 3 - 3 - .....

4 - 4 - 4 - 4 - .....

5 - 5 - 5 - 5 - .....

6 - 6 - 6 - 6 .....

7 - 7 - 7 - 7 .....

8 - 8 - 8 - 8 .....

5)

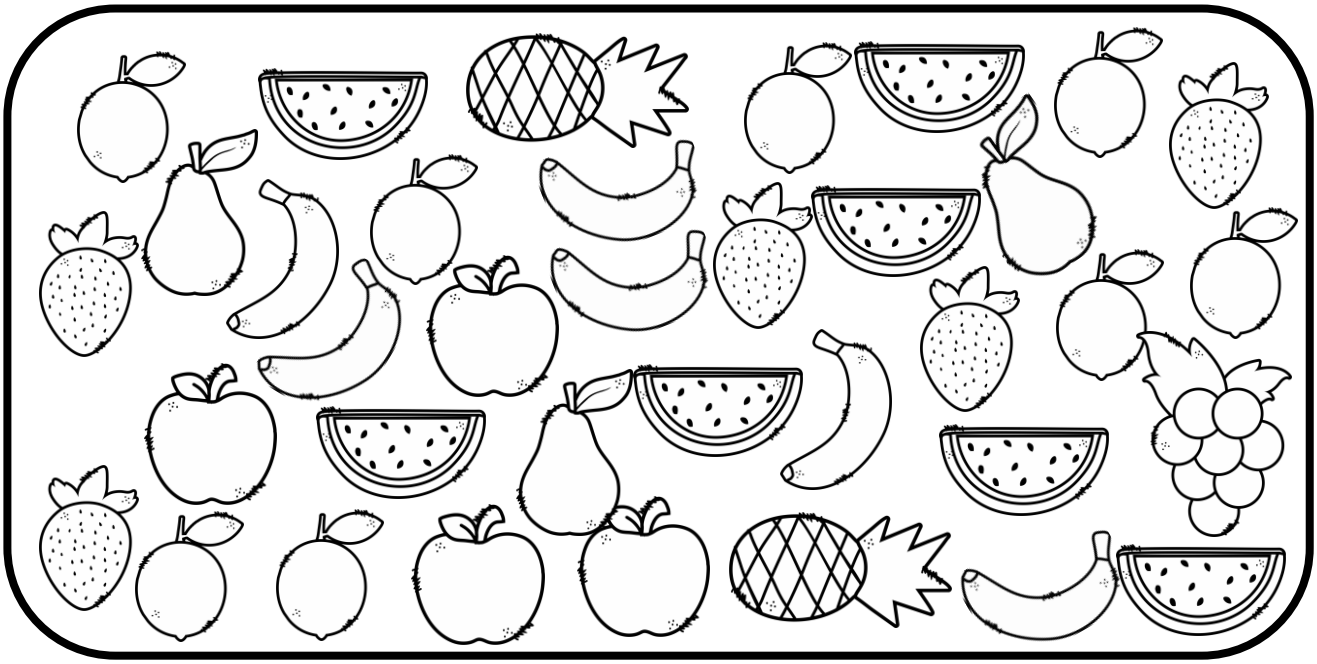

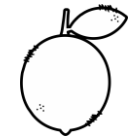

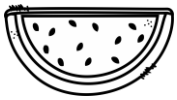

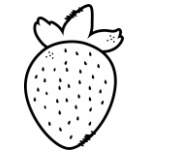

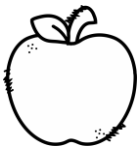

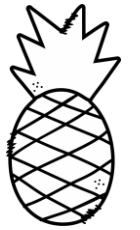

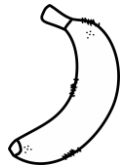

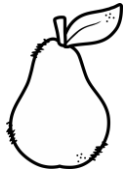

OBSERVE A LEGENDA E PEINTE UM QUADRINHO PARA CADA FRUTA REPRESENTADA NA IMAGEM ABAIXO:

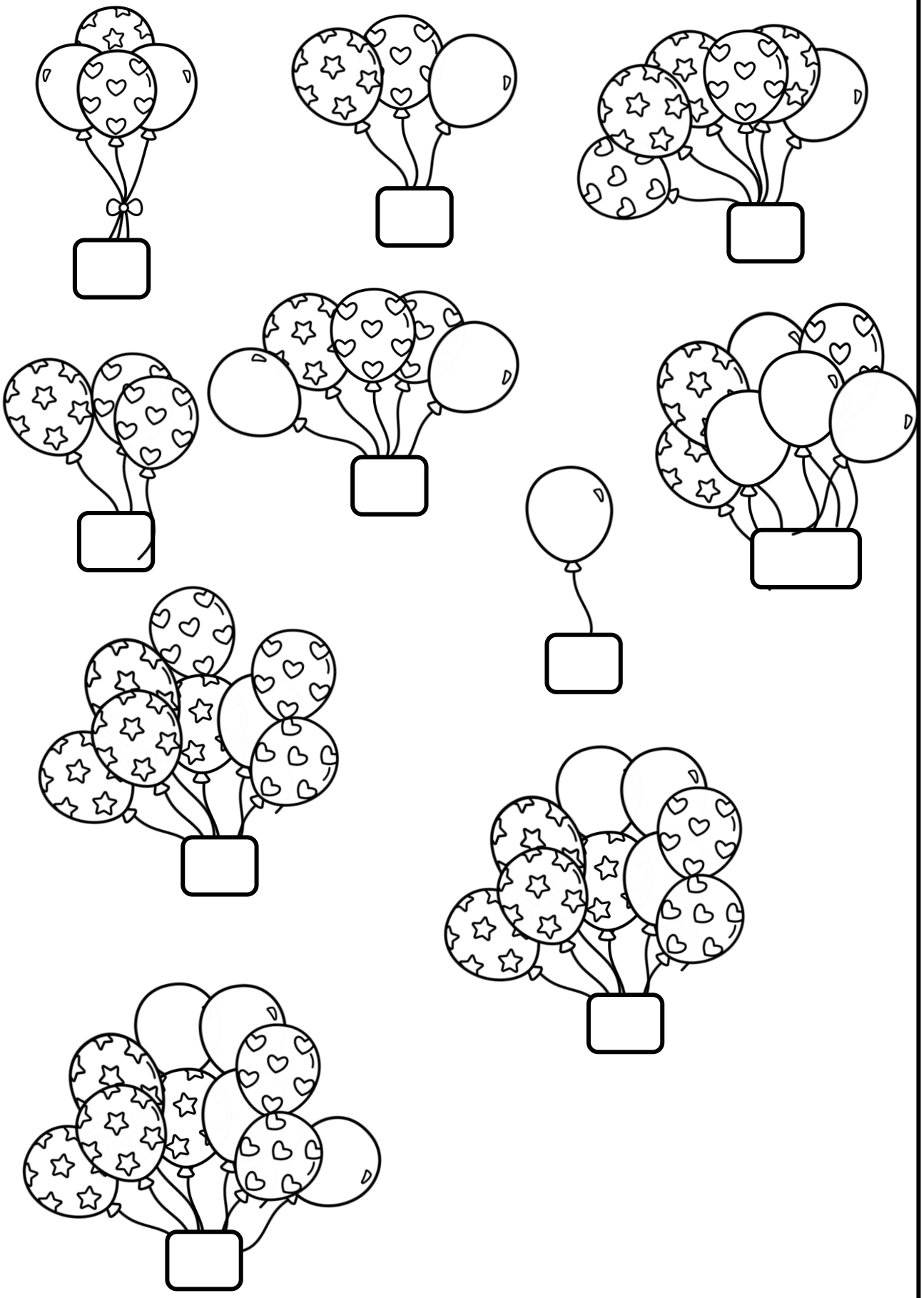

ESCREVA A QUANTIDADE DE BALÕES QUE HÁ EM CADA IMAGEM.

Estrelinha Pedagógica

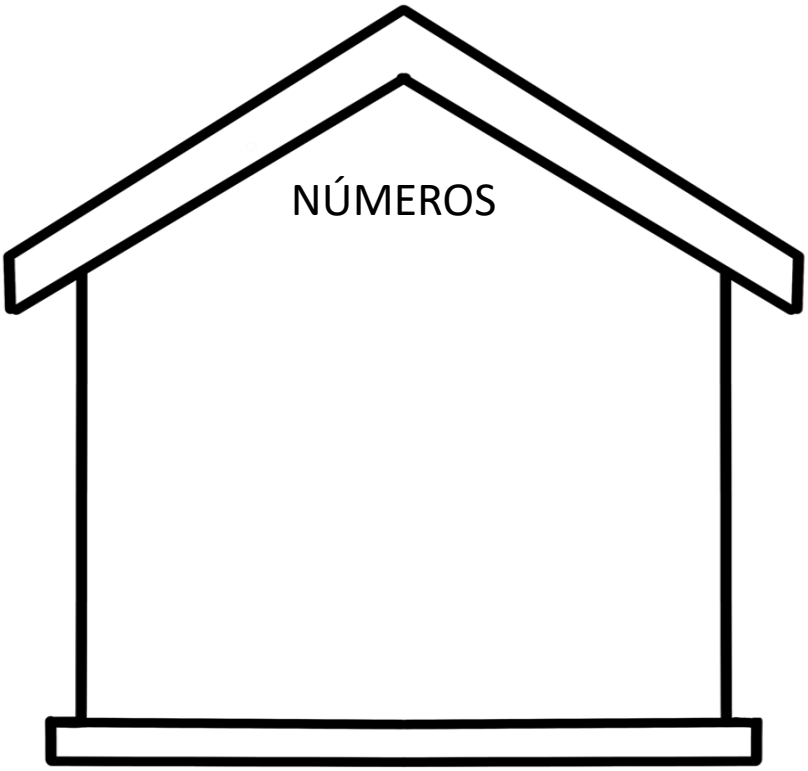

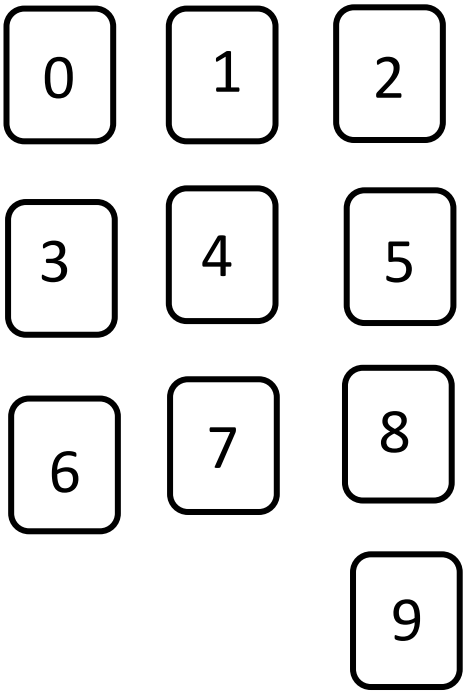

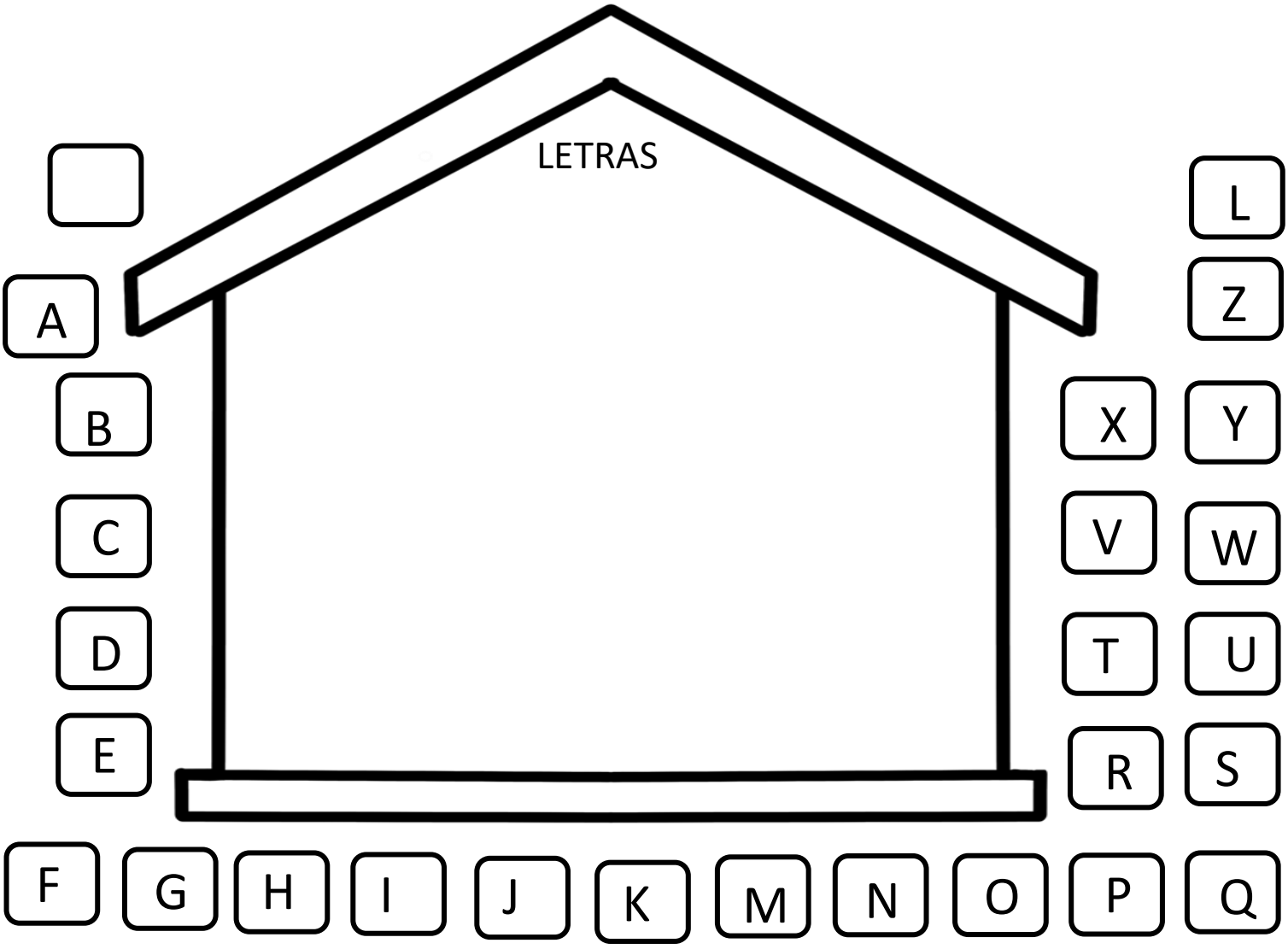

RECORTE AS CASINHAS E COLE O QUE ESTA SENDO PEDIDO

Estrelinha Pedagógica

RECORTE AS CASINHAS E COLE O QUE ESTA SENDO PEDIDO

Estrelinha Pedagógica

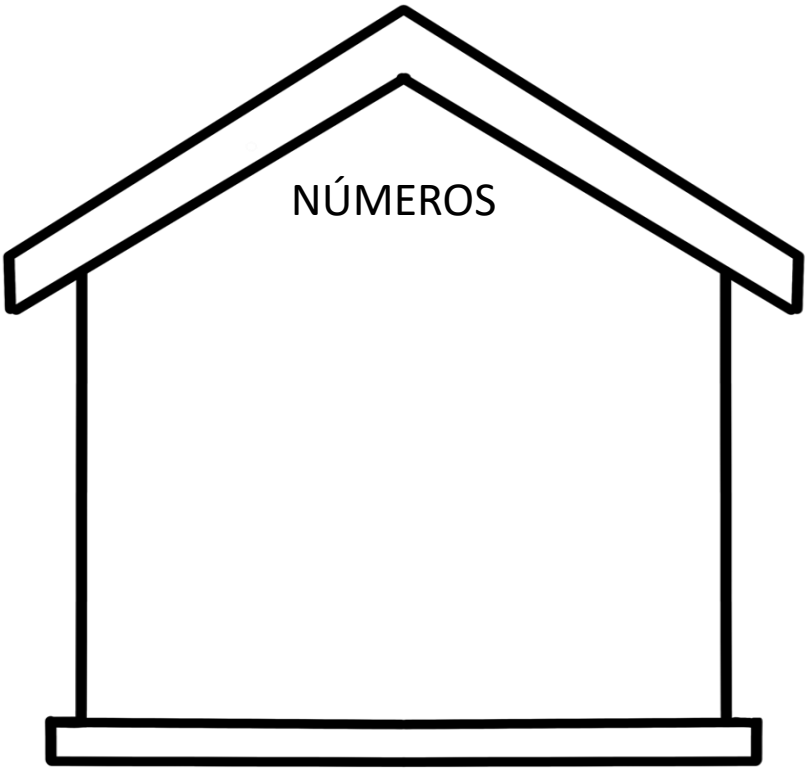

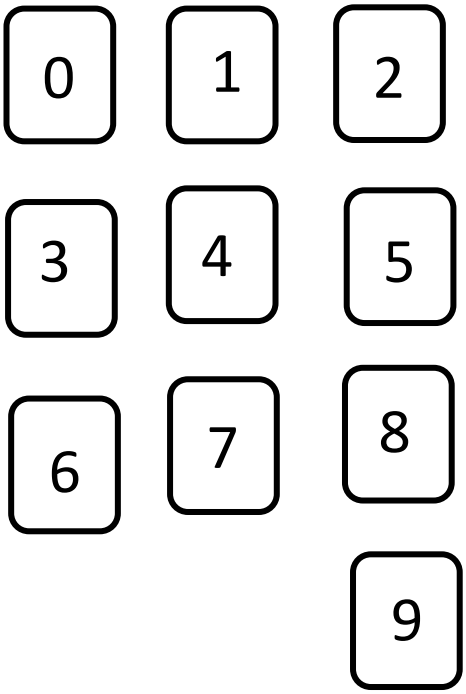

RECORTE AS CASINHAS E COLE O QUE ESTA SENDO PEDIDO

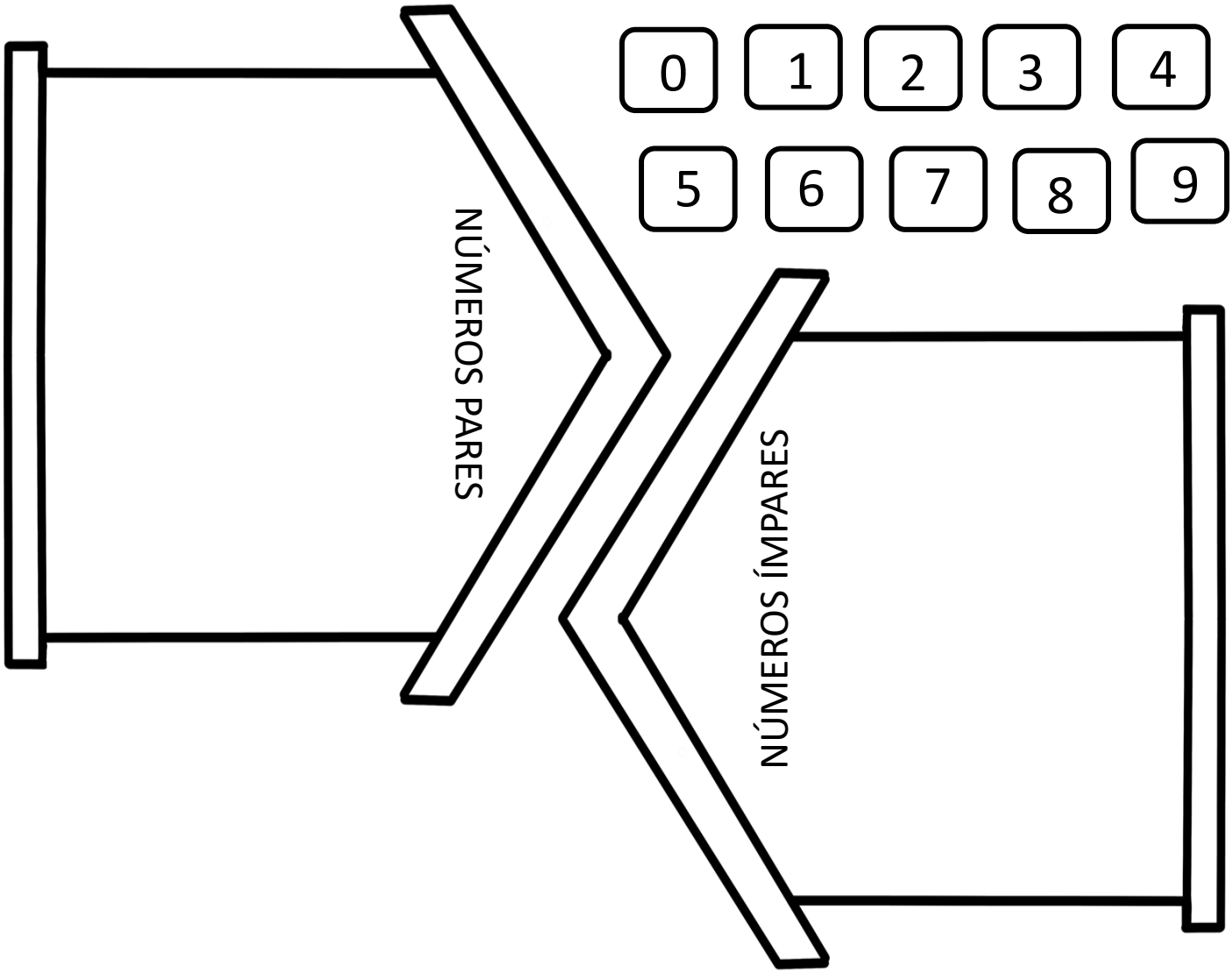